AP BIO INSTA-REVIEW

TOPIC 4.6

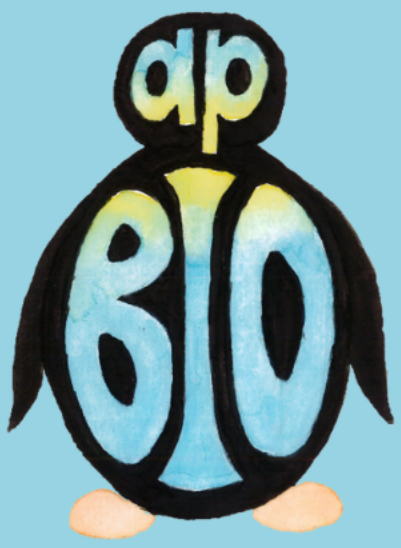

Cell Cycle

IST-1.B.1

In eukaryotes, cells divide and transmit genetic information via two highly regulated processes.

AP BIO INSTA-REVIEW

TOPIC 4.6

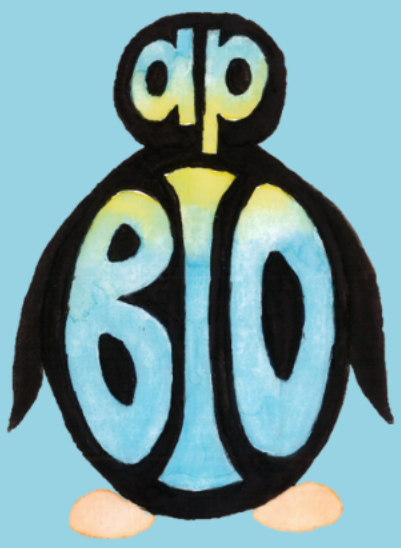

Cell Cycle

IST-1.B.2

The cell cycle is a highly regulated series of events for the growth and reproduction of cells—

a. The cell cycle consists of sequential stages of interphase (G_1, S, G_2), mitosis, and cytokinesis.

b. A cell can enter a stage (G_0) where it no longer divides, but it can reenter the cell cycle in response to appropriate cues. Nondividing cells may exit the cell cycle or be held at a particular stage in the cell cycle.

AP BIO INSTA-REVIEW

TOPIC 4.6

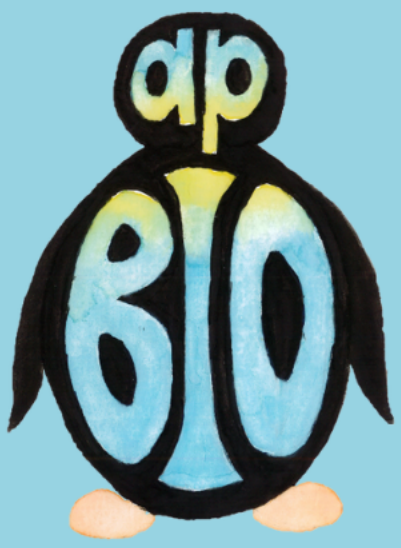

Cell Cycle

IST-1.C.1

Mitosis is a process that ensures the transfer of a complete genome from a parent cell to two genetically identical daughter cells–

a. Mitosis plays a role in growth, tissue repair, and asexual reproduction.
b. Mitosis alternates with interphase in the cell cycle.
c. Mitosis occurs in a sequential series of steps (prophase, metaphase, anaphase, telophase)

AP BIO INSTA-REVIEW

TOPIC

4.6

What are the three phases of the cell cycle?

AP BIO INSTA-REVIEW

TOPIC
4.6

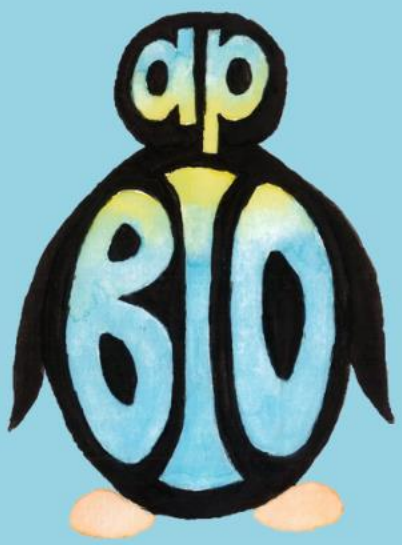

What are the three phases of the cell cycle?

Interphase
Mitosis
Cytokinesis

Note:
Interphase is BEFORE mitosis and cytokinesis is AFTER mitosis

AP BIO INSTA-REVIEW

TOPIC

4.6

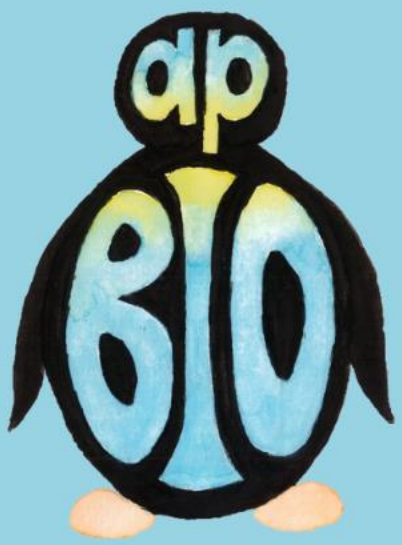

Which phase of interphase does the cell grow?

A. G_1

B. S

C. G_2

D. All of them

AP BIO INSTA-REVIEW

TOPIC 4.6

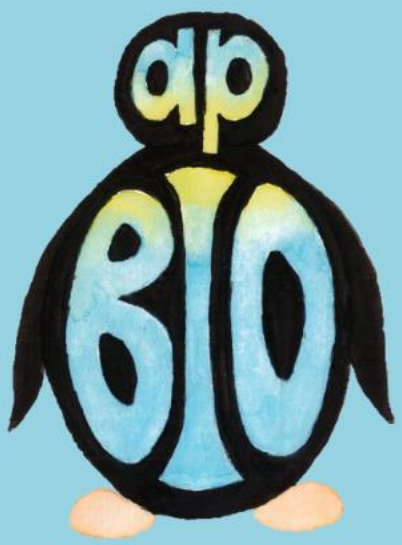

Which phase of interphase does the cell grow?

D. All of them (G_1, S, G_2)

Interphase is the phase that takes place before mitosis. During this phase, the cell will grow and, specifically through S phase, the DNA will be replicated (synthesized).

AP BIO INSTA-REVIEW

TOPIC

4.6

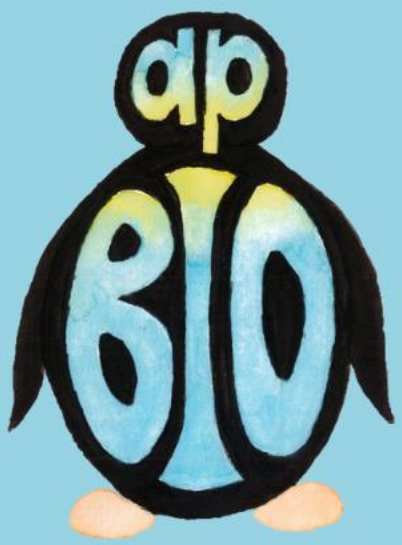

Which phase of interphase does DNA replication occur?

A. G_1

B. S

C. G_2

D. All of them

AP BIO INSTA-REVIEW

TOPIC 4.6

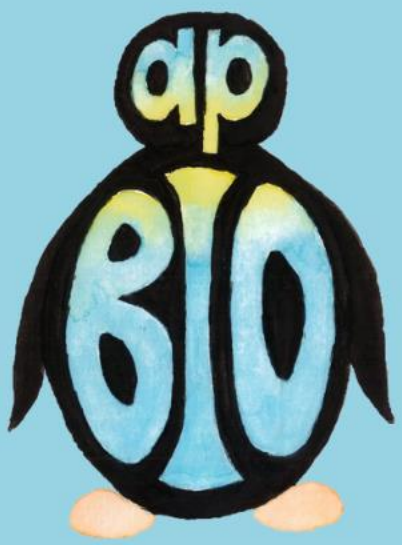

Which phase of interphase does DNA replication occur?

B. S

The S phase is part of interphase. During that phase of interphase, the DNA is synthesized. A copy of DNA is made so each cell will recieve an equal amount of DNA (and identical)

AP BIO INSTA-REVIEW

TOPIC

4.6

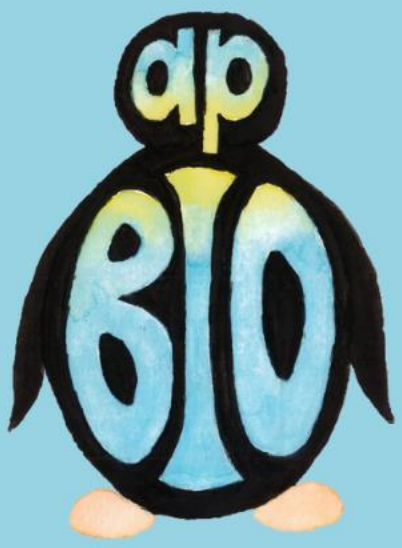

Mitosis divides...

A. Chromosomes

B. Cytoplasm

C. Nucleus

D. Organelles

AP BIO INSTA-REVIEW

TOPIC 4.6

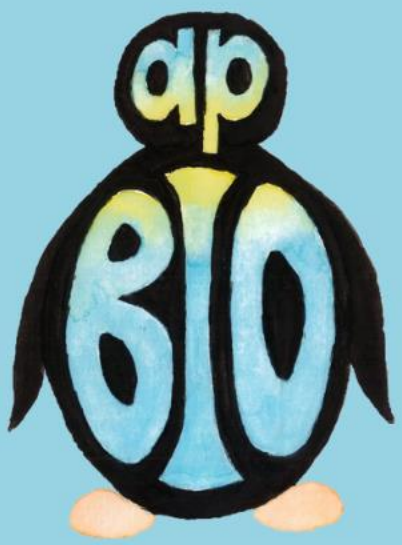

Mitosis divides...

C. Nucleus

Mitosis is nuclear division. This involves the separation of the chromosomes which results in two nuclei. Cytokinesis is the division of the cytoplasm which results in two cells.

AP BIO INSTA-REVIEW

TOPIC

4.6

Cytokinesis divides...

A. Chromosomes

B. Cytoplasm

C. Nucleus

D. Organelles

AP BIO INSTA-REVIEW

TOPIC 4.6

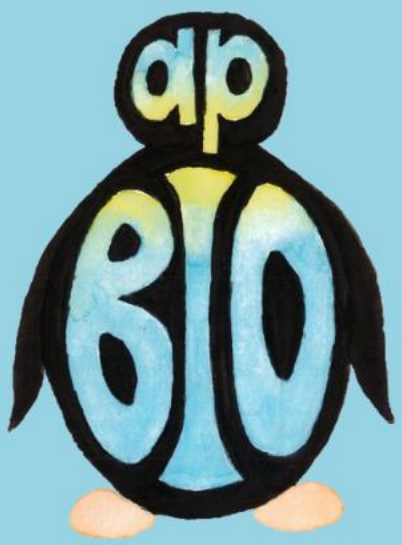

Cytokinesis divides...

B. Cytoplasm

Cytokinesis is the division of the cytoplasm which results in two cells. Mitosis is nuclear division. This involves the separation of the chromosomes which results in two nuclei.

AP BIO INSTA-REVIEW

TOPIC

4.6

A cell can undergo mitosis and not cytokinesis

A. True

B. False

AP BIO INSTA-REVIEW

TOPIC 4.6

A cell can undergo mitosis and not cytokinesis

A. True

This causes a cell to be multinucleated. An example of a cell that is multinucleated are skeletal muscle cells.

AP BIO INSTA-REVIEW

TOPIC

4.6

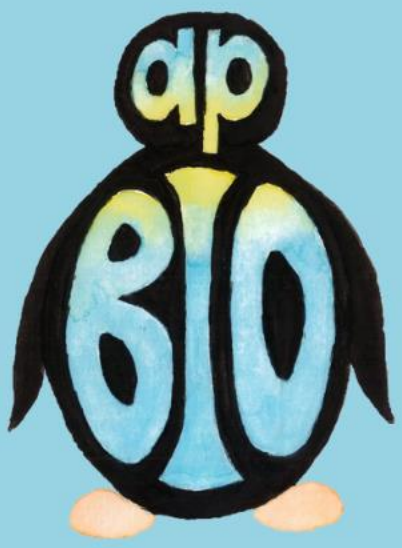

What is the result of mitosis without cytokinesis? Example.

AP BIO INSTA-REVIEW

TOPIC 4.6

What is the result of mitosis without cytokinesis? Example.

The cell will be multinucleated (so the cell will have multiple nuclei)

Ex: muscle cells

AP BIO INSTA-REVIEW

TOPIC

4.6

If the cell doesn't get the go ahead at G_1 checkpoint what happens?

AP BIO INSTA-REVIEW

TOPIC 4.6

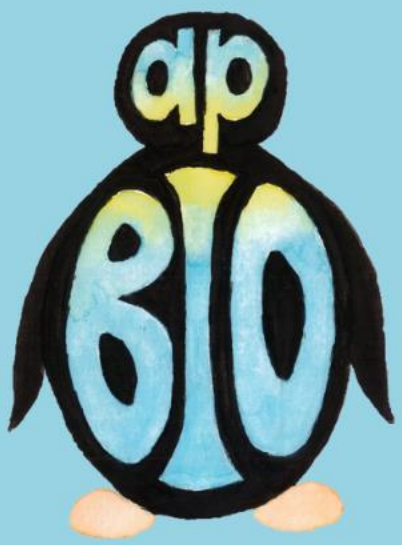

If the cell doesn't get the go ahead at G_1 checkpoint what happens?

The cell enters a non-dividing state called G_0.

AP BIO INSTA-REVIEW

TOPIC

4.6

Identify an example of a cell in G_0.

AP BIO INSTA-REVIEW

TOPIC

4.6

Identify an example of a cell in G_0.

Neurons

Muscles

Liver

AP BIO INSTA-REVIEW

TOPIC

4.6

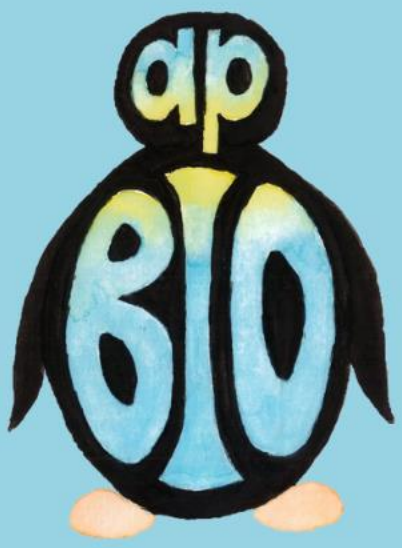

Which phase involves sister chromatids on middle plate?

A. Anaphase

B. Metaphase

C. Prophase

D. Telophase

AP BIO INSTA-REVIEW

TOPIC 4.6

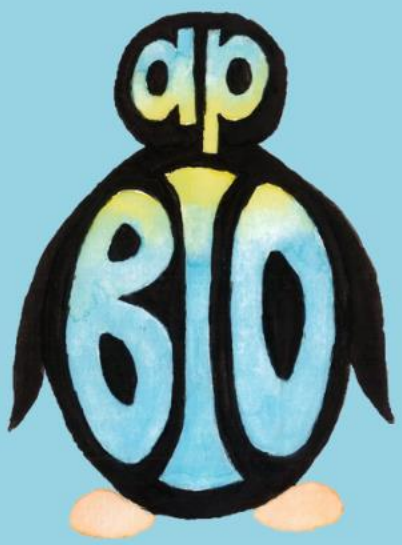

Which phase involves sister chromatids on middle plate?

B. Metaphase

Metaphase is when the sister chromatids align on the metaphase plate in the middle of the cell. The tug-of-war between microtubules allows for the chromatids to align in this format to ensure that cells get equal chromosomes.

AP BIO INSTA-REVIEW

TOPIC

4.6

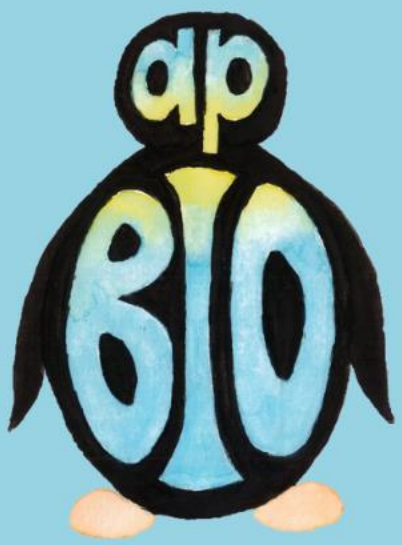

Which phase involves sister chromatids pairing?

A. Anaphase

B. Metaphase

C. Prophase

D. Telophase

AP BIO INSTA-REVIEW

TOPIC 4.6

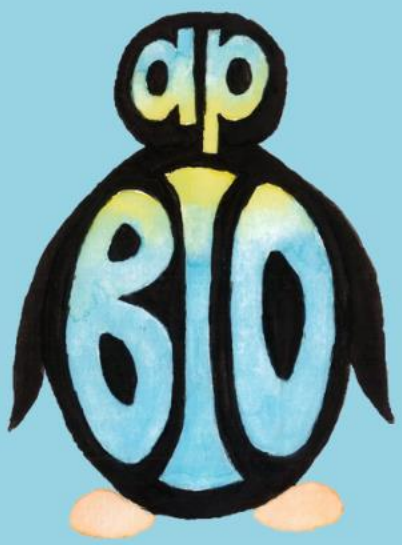

Which phase involves sister chromatids pairing?

C. Prophase

Prophase is when the cell is preparing to divide. The chromatin condenses, sister chromatids pair up, and mitotic spindles move to opposite poles.

AP BIO INSTA-REVIEW

TOPIC

4.6

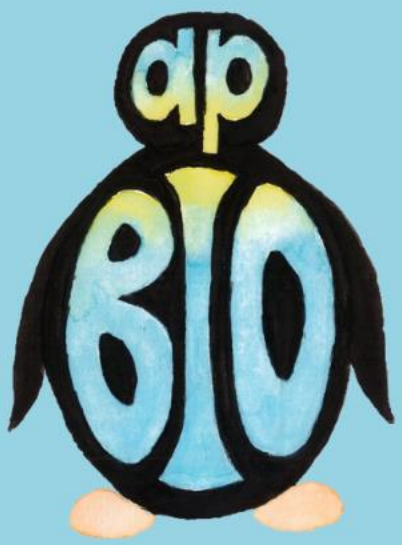

Which phase involves single chromatids moving to poles?

A. Anaphase

B. Metaphase

C. Prophase

D. Telophase

AP BIO INSTA-REVIEW

TOPIC 4.6

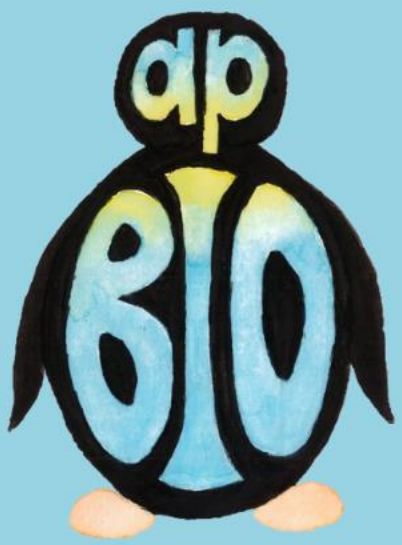

Which phase involves single chromatids moving to poles?

A. Anaphase

Anaphase involves the sister chromatids moving apart to opposite poles. The microtubules are attached to each centromere and shorten which "reels" the chromosomes to the poles.

AP BIO INSTA-REVIEW

TOPIC

4.6

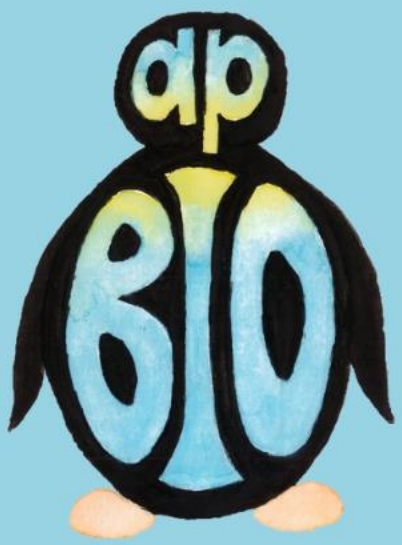

Which phase involves nuclear envelope forming?

A. Anaphase

B. Metaphase

C. Prophase

D. Telophase

AP BIO INSTA-REVIEW

TOPIC 4.6

Which phase involves nuclear envelope forming?

D. Telophase

Telophase forms the two new nuclei. This is when the new nuclear envelope is forming around the chromosomes that have separated to opposite poles. The chromosomes decondense to form chromatin.

AP BIO INSTA-REVIEW

TOPIC

4.6

Cancer treatment involves chemotherapy with drugs that inhibit microtubules from depolymerizing. Which phase would the cell be stopped in?

A. Anaphase

B. Metaphase

C. Prophase

D. Telophase

AP BIO INSTA-REVIEW

TOPIC
4.6

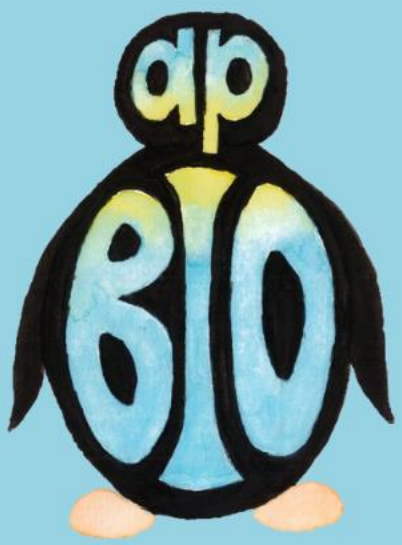

Cancer treatment involves chemotherapy with drugs that inhibit microtubules from depolymerizing. Which phase would the cell be stopped in?
B. Metaphase

Metaphase is the phase where the sister chromatids are bound to microtubules on the metaphase plate while anaphase is the depolymerizing of the microtubules to pull them to the opposite poles.

AP BIO INSTA-REVIEW

TOPIC

4.6

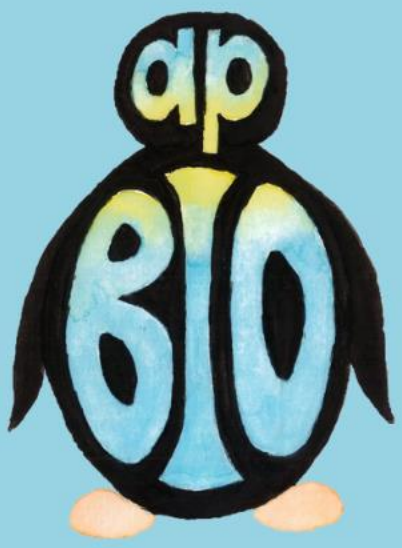

How does the parent and daughter cell compare in mitosis?

AP BIO INSTA-REVIEW

TOPIC 4.6

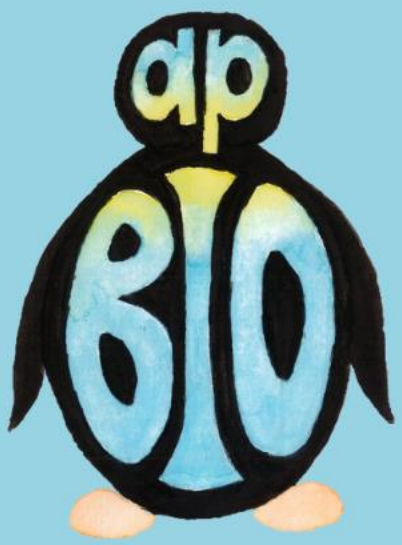

How does the parent and daughter cell compare in mitosis?

Parent cell AND daughter cells are diploid (2N)

Parent cell AND daughter cells are genetically identical

AP BIO INSTA-REVIEW

TOPIC

4.6

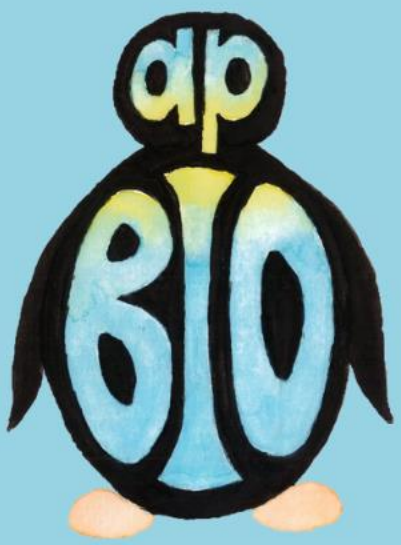

How many rounds of replication of DNA before mitosis?

A. 0

B. 1

C. 2

D. 3

AP BIO INSTA-REVIEW

TOPIC 4.6

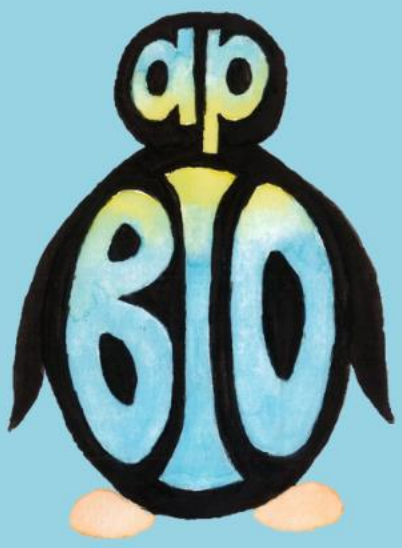

How many rounds of replication of DNA before mitosis?

B. 1

The daughter cells need to be identical. In order to create two identical cells from one cell, you need to <u>replicate the DNA once</u> then divide the cell once.

AP BIO INSTA-REVIEW

TOPIC

4.6

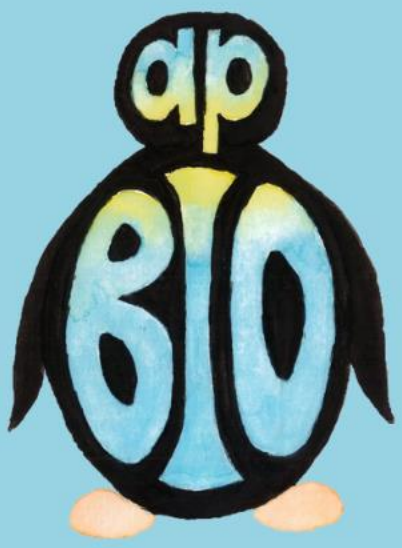

How many rounds of division in mitosis?

A. 0

B. 1

C. 2

D. 3

AP BIO INSTA-REVIEW

TOPIC 4.6

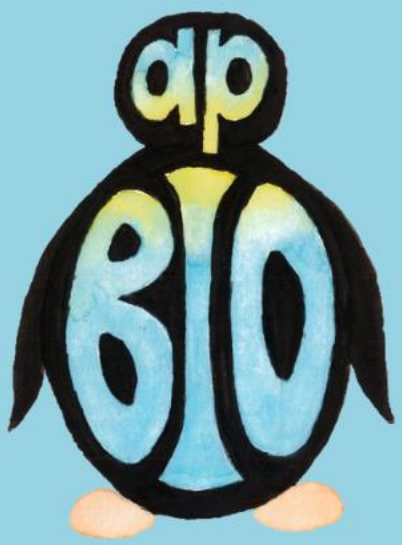

How many rounds of division in mitosis?

B. 1

The daughter cells need to be identical. In order to create two identical cells from one cell, you need to replicate the DNA once then <u>divide the cell once</u>.

AP BIO INSTA-REVIEW

TOPIC

4.6

Independent Assortment?

A. Does NOT occur

B. Does occur

AP BIO INSTA-REVIEW

TOPIC 4.6

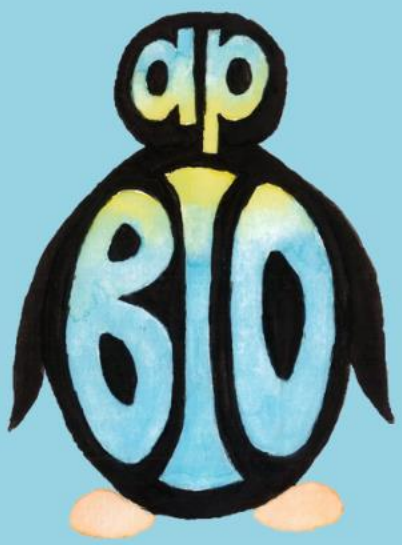

Independent Assortment?

A. Does NOT occur

Independent assortment involves the homologous chromosomes aligning on the metaphase plate. This leads to genetic diversity as the maternal and paternal chromosomes will segregate into different cells. Since mitosis involves sister chromatids which are identical, then independent assortment does not occur.

AP BIO INSTA-REVIEW

TOPIC

4.6

Crossing Over?

A. Does NOT occur

B. Does occur

AP BIO INSTA-REVIEW

TOPIC 4.6

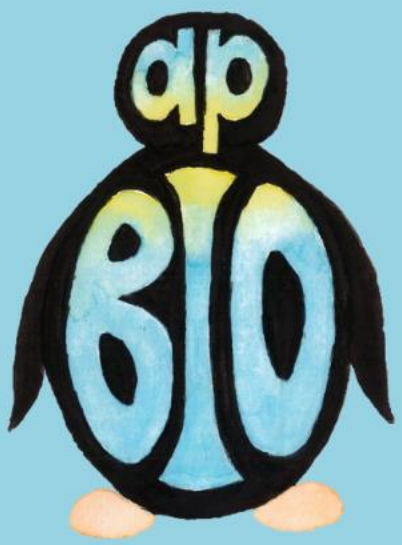

Crossing Over?

A. Does NOT occur

Crossing over involves nonsister chromatids exchanging genetic information. Mitosis involves sister chromatids so crossing over does not occur.

AP BIO INSTA-REVIEW

TOPIC

4.6

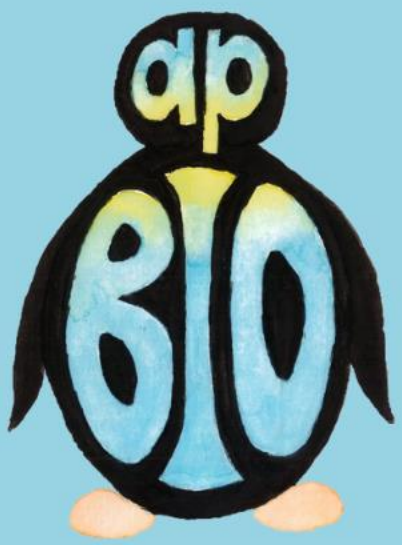

Which phase of interphase is responsible for DNA replication?

A. G_1

B. G_2

C. M

D. S

AP BIO INSTA-REVIEW

TOPIC 4.6

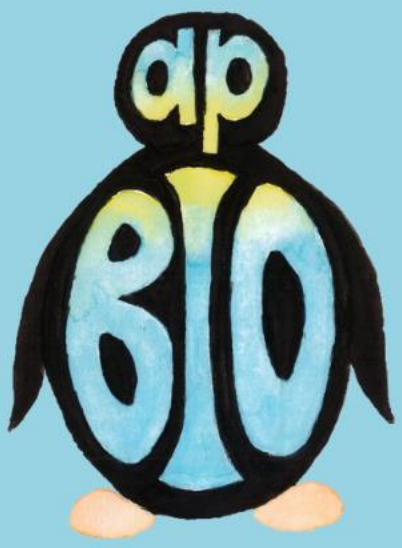

Which phase of interphase is responsible for DNA replication?

D. S

DNA replication involves synthesizing a new DNA strand. This takes place during interphase, specifically the S phase.

AP BIO INSTA-REVIEW

TOPIC

4.6

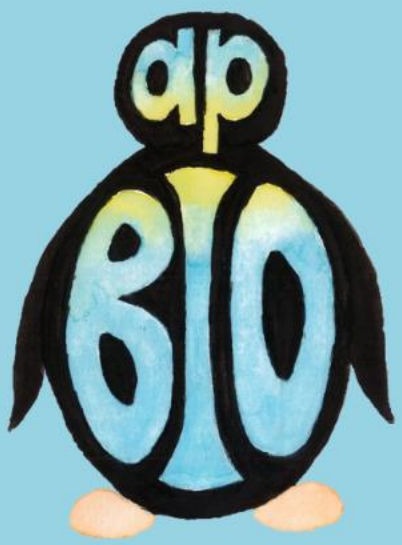

Which of the following is not part of interphase?

A. G_1

B. G_2

C. M

D. S

AP BIO INSTA-REVIEW

TOPIC 4.6

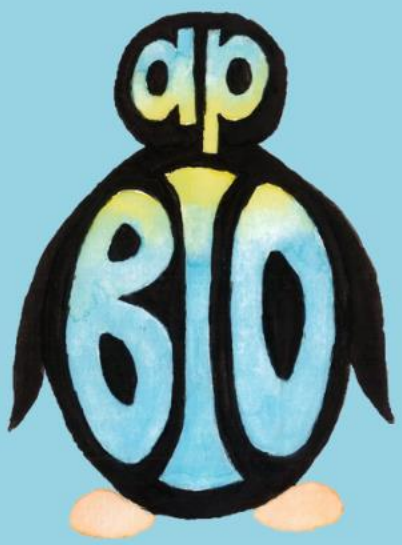

Which of the following is not part of interphase?

C. M

Interphase is the phase preceding the mitotic phase (M). The cell is preparing to divide by growing, replicating its DNA, and synthesizing organelles. The three phases are G_1, S, and G_2.

AP BIO INSTA-REVIEW

TOPIC

4.6

The cell grows through all three phases of interphase.

A. True

B. False

AP BIO INSTA-REVIEW

TOPIC

4.6

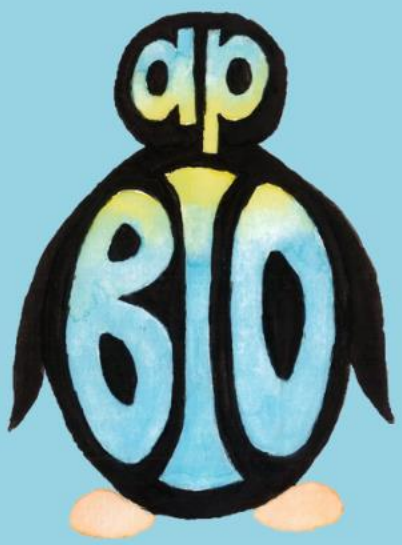

The cell grows through all three phases of interphase.

A. True

As the cell prepares to divide, the cell will grow through all of the phases of interphase.

AP BIO INSTA-REVIEW

TOPIC

4.6

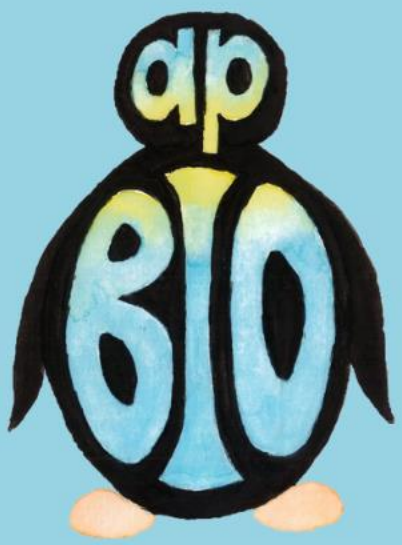

Interphase occurs ____ mitosis in the cell cycle.

A. After

B. Before

C. During

AP BIO INSTA-REVIEW

TOPIC 4.6

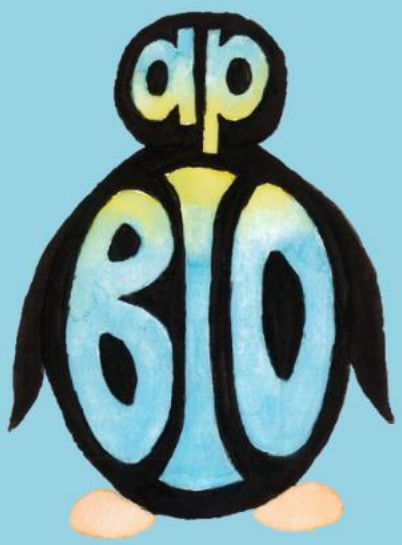

Interphase occurs ____ mitosis in the cell cycle.

B. Before

Interphase is the longest phase and it precedes mitosis. During interphase, the cell prepares to divide by growing and replicating chromosomes. This must take place prior to nuclear or cellular division.

AP BIO INSTA-REVIEW

TOPIC

4.6

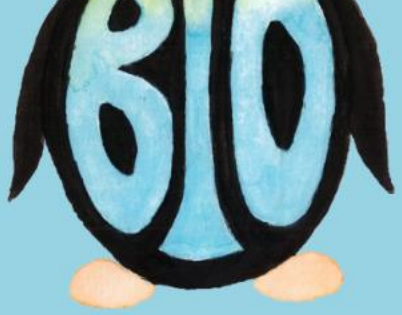

Cytokinesis occurs ____ mitosis in the cell cycle

A. After

B. Before

C. During

AP BIO INSTA-REVIEW

TOPIC 4.6

Cytokinesis occurs ____ mitosis in the cell cycle

A. After

Mitosis is the division of the nucleus and cytokinesis is division of the cytoplasm. The cell must divide the nucleus prior to dividing the cell or the resulting daughter cell will not have a nucleus. Cytokinesis must take place after mitosis.

AP BIO INSTA-REVIEW

TOPIC

4.6

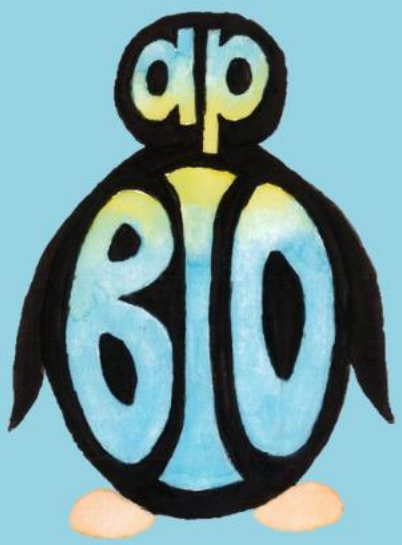

Identify the four phases of mitosis

AP BIO INSTA-REVIEW

TOPIC

4.6

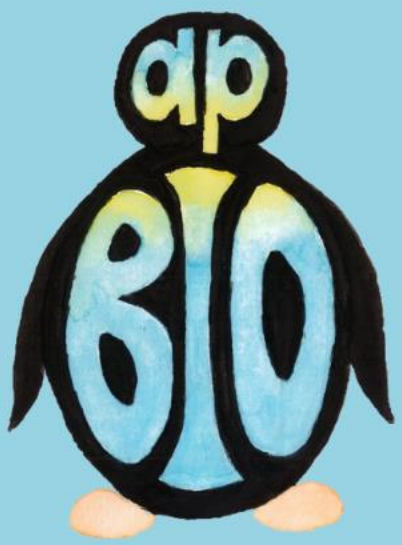

Identify the four phases of mitosis

> Prophase
> Metaphase
> Anaphase
> Telophase

AP BIO INSTA-REVIEW

TOPIC

4.6

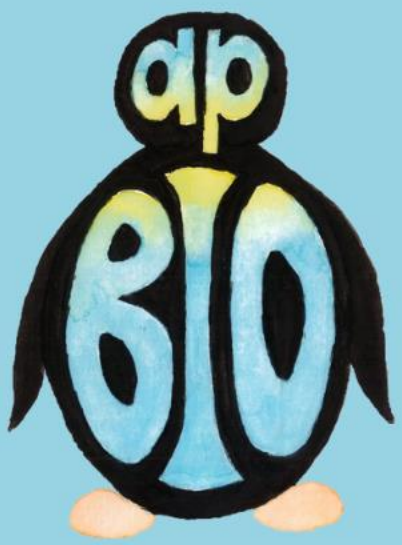

Phase of mitosis that chromosomes condense and pair

A. Anaphase
B. Metaphase
C. Prophase
D. Telophase

AP BIO INSTA-REVIEW

TOPIC 4.6

Phase of mitosis that chromosomes condense and pair

C. Prophase

Prophase is when the cell is preparing to divide. The chromatin condenses, sister chromatids pair up, and mitotic spindles move to opposite poles.

AP BIO INSTA-REVIEW

TOPIC

4.6

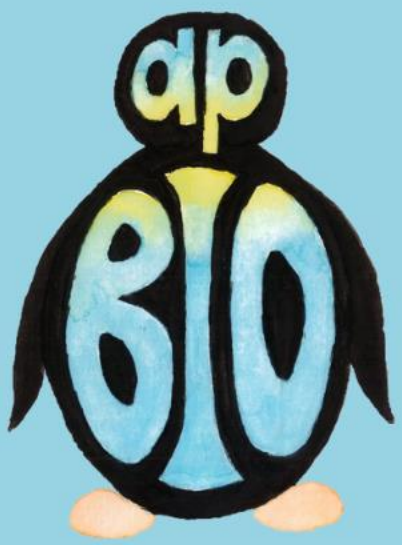

Phase of mitosis when sister chromatids are pulled to opposite poles.

A. Anaphase
B. Metaphase
C. Prophase
D. Telophase

AP BIO INSTA-REVIEW

TOPIC 4.6

Phase of mitosis when sister chromatids are pulled to opposite poles.

A. Anaphase

Anaphase involves the sister chromatids moving apart to opposite poles. The microtubules are attached to each centromere and shorten which "reels" the chromosomes to the poles.

AP BIO INSTA-REVIEW

TOPIC

4.6

Phase of mitosis when sister chromatids align on plate in middle of the cell

A. Anaphase
B. Metaphase
C. Prophase
D. Telophase

AP BIO INSTA-REVIEW

TOPIC 4.6

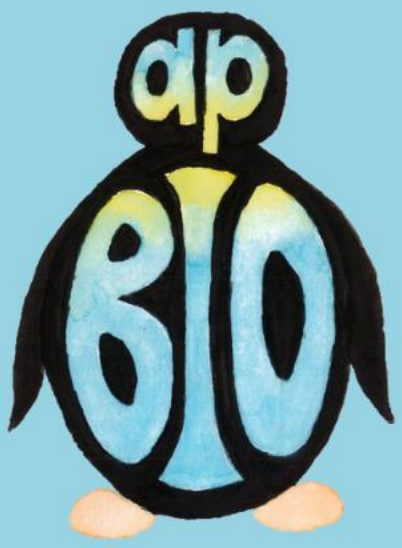

Phase of mitosis when sister chromatids align on plate in middle of the cell

B. Metaphase

Metaphase is when the sister chromatids align on the metaphase plate in the middle of the cell. The tug-of-war between microtubules allows for the chromatids to align in this format to ensure that cells get equal chromosomes.

AP BIO INSTA-REVIEW

TOPIC

4.6

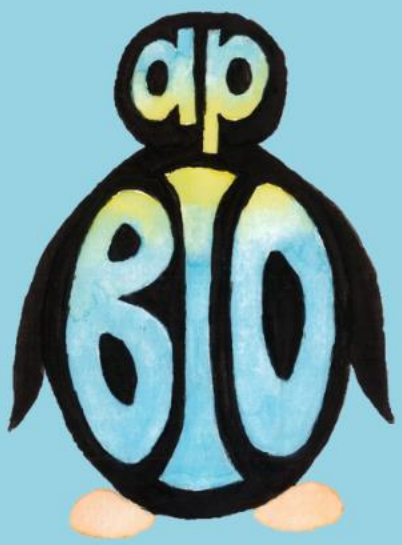

Phase of mitosis when two nuclear envelopes form.

A. Anaphase

B. Metaphase

C. Prophase

D. Telophase

AP BIO INSTA-REVIEW

TOPIC 4.6

Phase of mitosis when two nuclear envelopes form.

D. Telophase

Telophase forms the two new nuclei. This is when the new nuclear envelope is forming around the chromosomes that have separated to opposite poles. The chromosomes decondense to form chromatin.

AP BIO INSTA-REVIEW

TOPIC

4.6

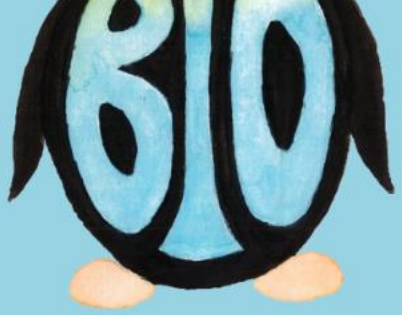

Microtubules unable to depolymerize would stop the cell cycle in what phase?

A. Anaphase
B. Metaphase
C. Prophase
D. Telophase

AP BIO INSTA-REVIEW

TOPIC 4.6

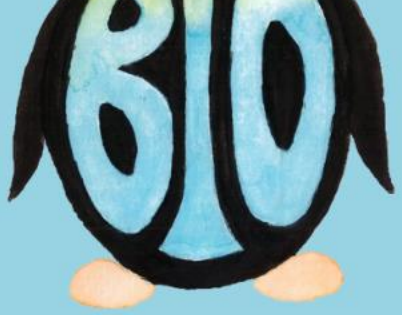

Microtubules unable to depolymerize would stop the cell cycle in what phase?

B. Metaphase

Metaphase is when the sister chromatids align on the metaphase plate in the middle of the cell. The tug-of-war between microtubules allows for the chromatids to align in this format to ensure that cells get equal chromosomes.