# AP BIO INSTA-REVIEW

TOPIC
6.8

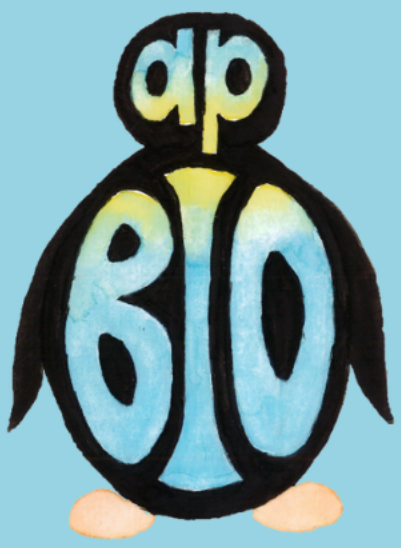


## Biotechnology

### IST-1.P.1

Genetic engineering techniques can be used to analyze and manipulate DNA and RNA–

a. Electrophoresis separates molecules according to size and charge.
b. During polymerase chain reaction (PCR), DNA fragments are amplified.
c. Bacterial transformation introduces DNA into bacterial cells.
d. DNA sequencing determines the order of nucleotides in a DNA molecule

# AP BIO INSTA-REVIEW

TOPIC

6.8

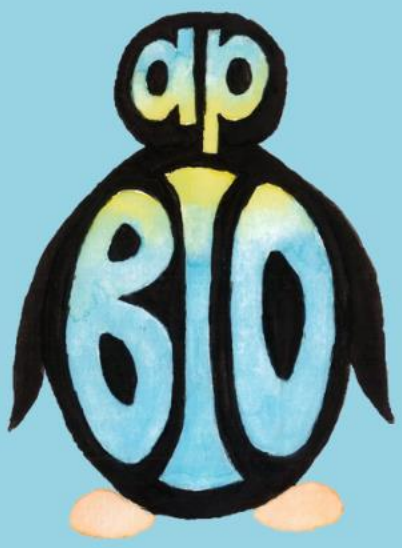


Which DNA tech separates fragments by size/charge?

A. Gel electrophoresis

B. PCR

C. Sequencing

D. Transformation

# AP BIO INSTA-REVIEW

TOPIC
6.8

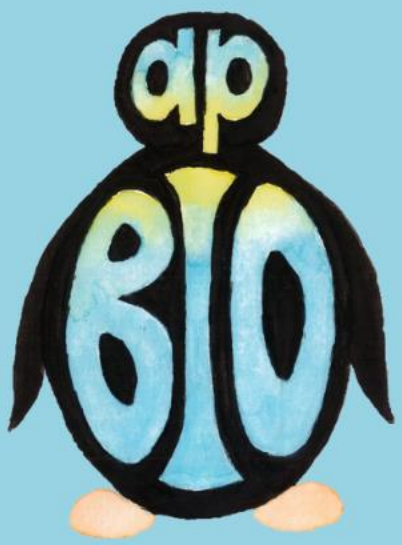


Which DNA tech separates fragments by size/charge?

A. Gel electrophoresis

Gel electrophoresis involves using an electrical current to draw DNA, RNA, or protein through a gel. The gel has pores which allows the small fragments to travel farther.

# AP BIO INSTA-REVIEW

TOPIC

6.8

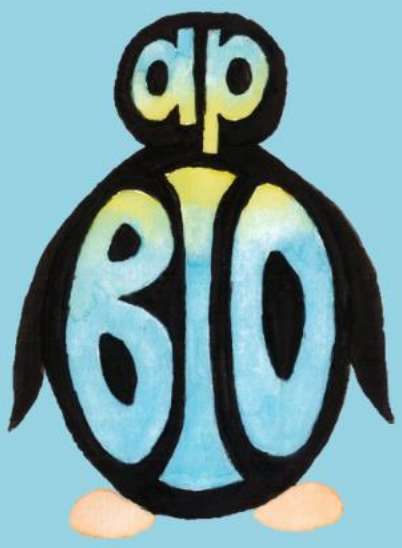


**Why does the DNA move towards positive end?**

A. Deoxyribose is negatively charged
B. Deoxyribose is positively charged
C. Phosphate is negatively charged
D. Phosphate is positively charged

# AP BIO INSTA-REVIEW

TOPIC

6.8

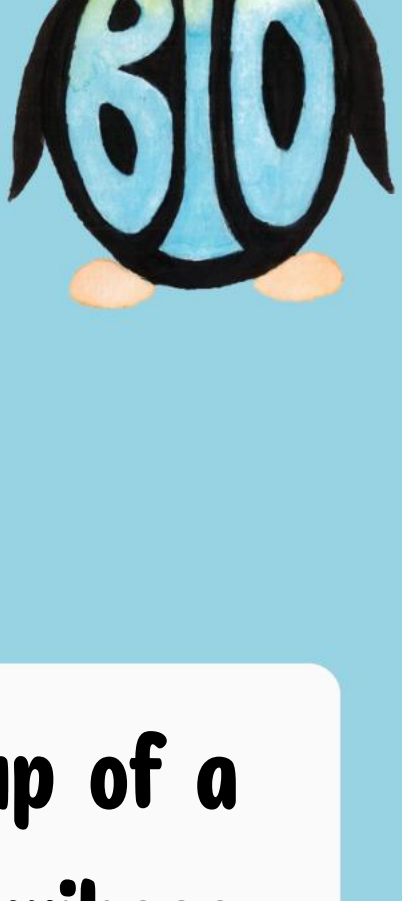


Why does the DNA move towards positive end?

C. Phosphate is negatively charged

Recall, DNA is made up of a nitrogenous base, deoxyribose, and a phosphate group.

The phosphate group is negatively charged with $PO_4^{2-}$ so it will be attracted to the positive end.

# AP BIO INSTA-REVIEW

TOPIC

6.8

Which fragments travel farther?

A. Small

B. Large

# AP BIO INSTA-REVIEW

TOPIC

6.8

Which fragments travel farther?

A. Small

Smaller fragments are able to pass through the pores quicker.

Another teacher describes it visually as comparing an adult to a kid in the ballpit of the playground. The child will be able to get out of the ballpit easier than the adult.

# AP BIO INSTA-REVIEW

TOPIC

6.8

What cuts the DNA prior to running gel electrophoresis?

A. DNA polymerase

B. Helicase

C. Ligase

D. Restriction enzyme

# AP BIO INSTA-REVIEW

TOPIC

6.8

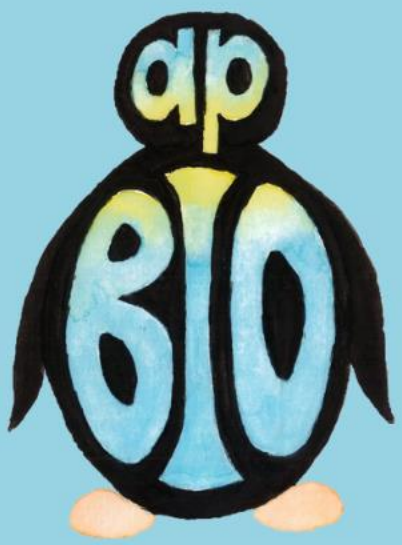


What cuts the DNA prior to running gel electrophoresis?

D. Restriction enzyme

Restriction enzymes will cut the DNA at specific restriction sites. This will form fragments that are run on a gel electrtophoresis. When comparing two strands of DNA, researchers will use the same restriction enzymes.

# AP BIO INSTA-REVIEW

TOPIC

6.8

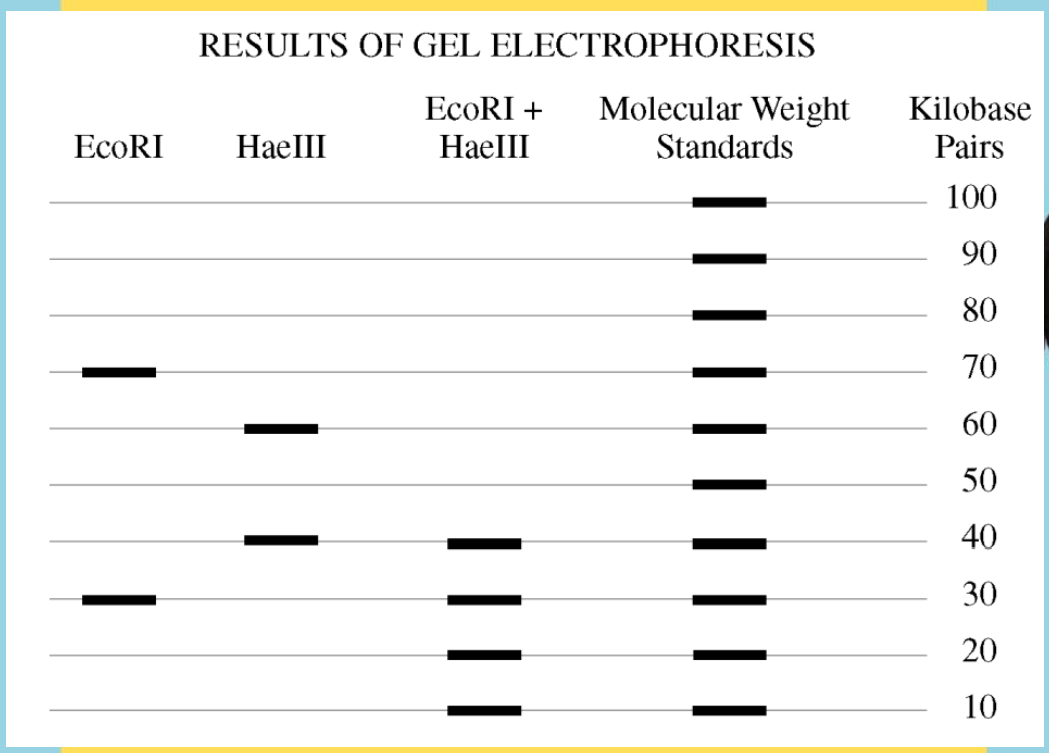


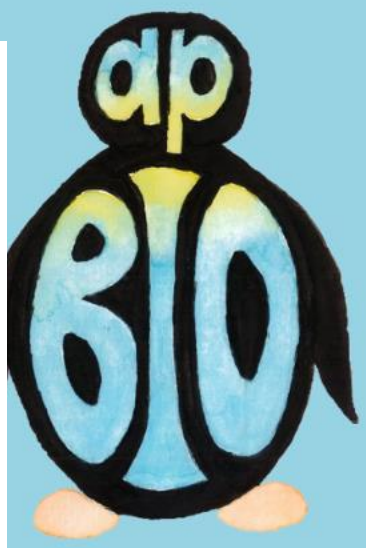


**Minimum restriction sites for ECO on plasmid to get this?**

A. 1

B. 2

C. 3

D. 4

# AP BIO INSTA-REVIEW

TOPIC

6.8

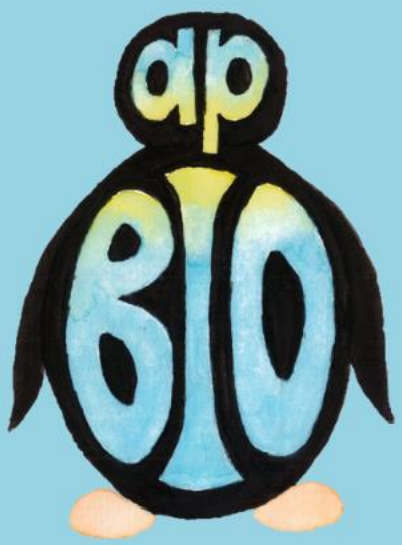


**Minimum restriction sites for ECO on plasmid to get this?**

**B. 2**

Plasmids are circular DNA. If you look at the gel electrophoresis, you would observe that ECO has 2 fragments which means it was cut 2 times. If it was cut 2 times, there must be 2 restriction enzymes

# AP BIO INSTA-REVIEW

TOPIC

6.8

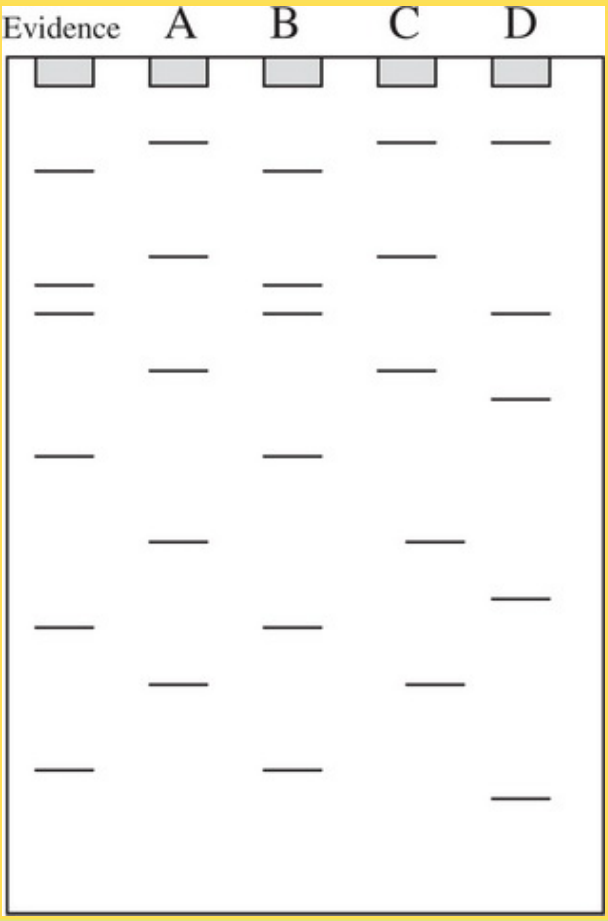


Which suspect was at crime scene?

A. A

B. B

C. C

D. D

@APBIOPENGUINS

# AP BIO INSTA-REVIEW

TOPIC

6.8

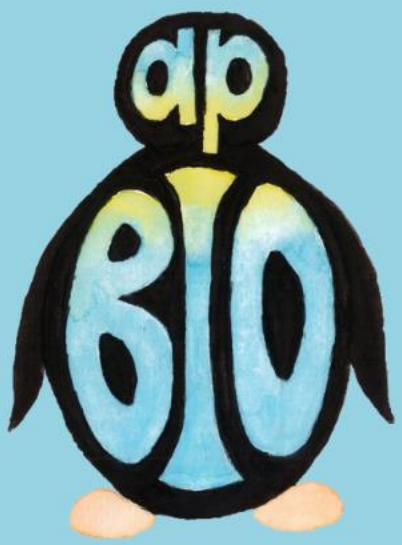


Which suspect was at crime scene?

B. B

When comparing the banding pattern between the crime scene and the suspects, it is observable that section B has the same bands as the restaurant.

# AP BIO INSTA-REVIEW

TOPIC

6.8

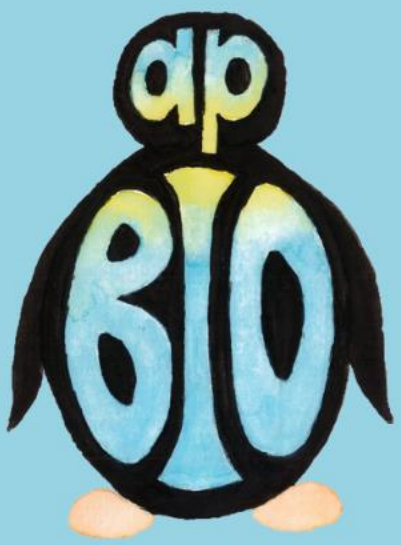


Which DNA tech is responsible for multiple copies of a gene?

A. Gel electrophoresis

B. PCR

C. Sequencing

D. Transformation

# AP BIO INSTA-REVIEW

TOPIC
6.8

Which DNA tech is responsible for multiple copies of a gene?

B. PCR

PCR stands for polymerase chain reaction. This procedure will create multiple copies of a certain DNA to compare and run testing on.

# AP BIO INSTA-REVIEW

TOPIC

6.8

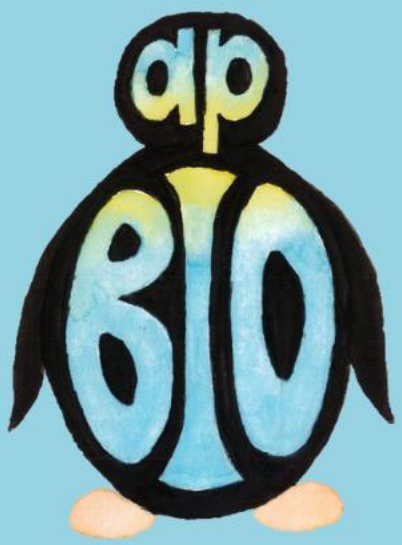


**What does PCR stand for?**

# AP BIO INSTA-REVIEW

TOPIC

6.8

What does PCR stand for?

Polymerase Chain Reaction

# AP BIO INSTA-REVIEW

TOPIC

6.8

PCR uses a specific type of polymerase, why and where does it come from?

# AP BIO INSTA-REVIEW

TOPIC

6.8

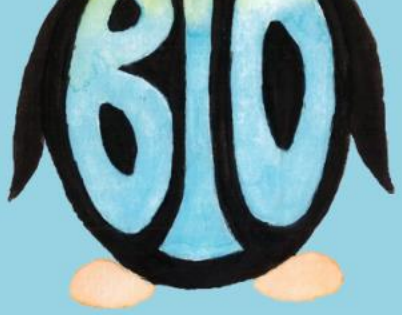


PCR uses a specific type of polymerase, why and where does it come from?

PCR involves a heating up then cooling cycle. Proteins (polymerase) denature in high temperatures so heat resistant polymerase from thermophile prokaryotes is needed to allow the enzymes to remain functional after heating phase.

# AP BIO INSTA-REVIEW

TOPIC

6.8

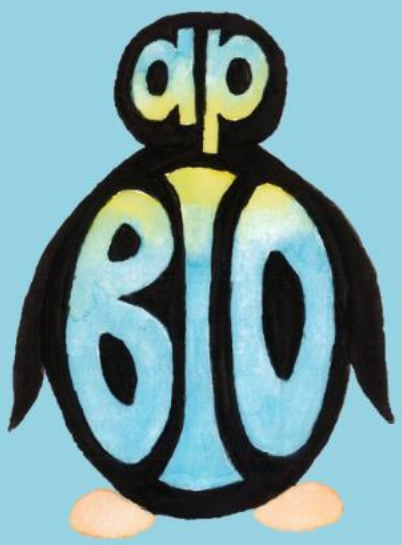


**What is the function of the heating process in PCR?**

# AP BIO INSTA-REVIEW

TOPIC

6.8

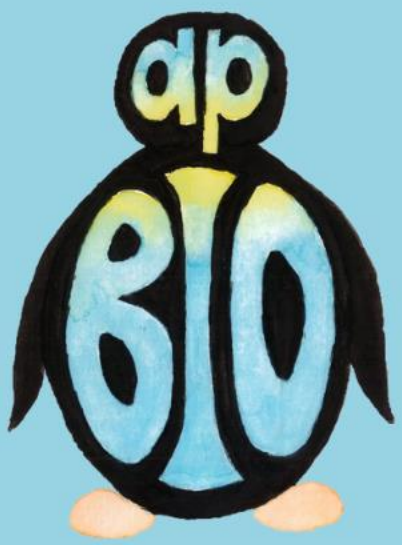


What is the function of the heating process in PCR?

> Break the hydrogen bonds between the two strands

> Allows the strands to be single stranded to allow for the replication to take place in future steps

# AP BIO INSTA-REVIEW

TOPIC

6.8

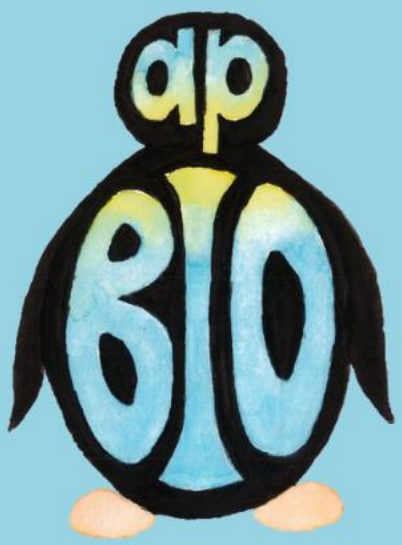


Which DNA tech involves adding plasmid to prokaryote?

A. Gel electrophoresis

B. PCR

C. Sequencing

D. Transformation

# AP BIO INSTA-REVIEW

TOPIC

6.8

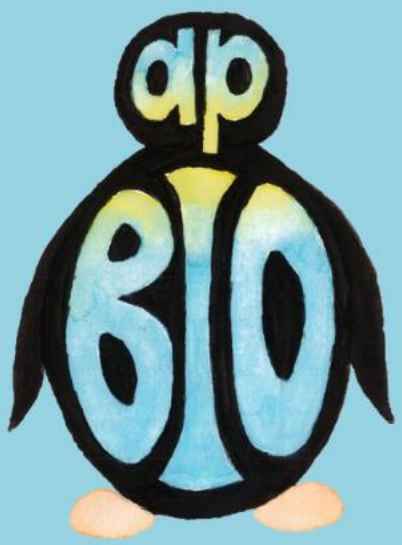


Which DNA tech involves adding plasmid to prokaryote?

D. Transformation

Transformation is a process by which foreign DNA is introduced into a cell. During this lab, we added a plasmid to a solution with E. coli then heat shocked to introduce the plasmid into the bacteria. It is then transformed into an antibotic resistant bacteria.

# AP BIO INSTA-REVIEW

TOPIC

6.8

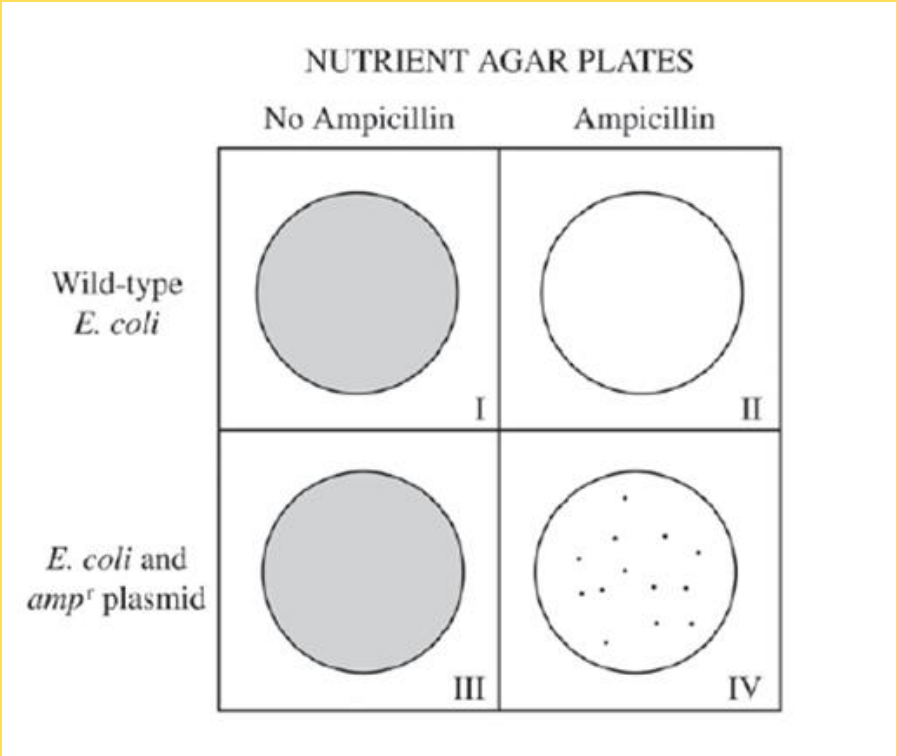


Plate has non transformed bacteria & no antibiotics

A. I

B. II

C. III

D. IV

# AP BIO INSTA-REVIEW

TOPIC

6.8

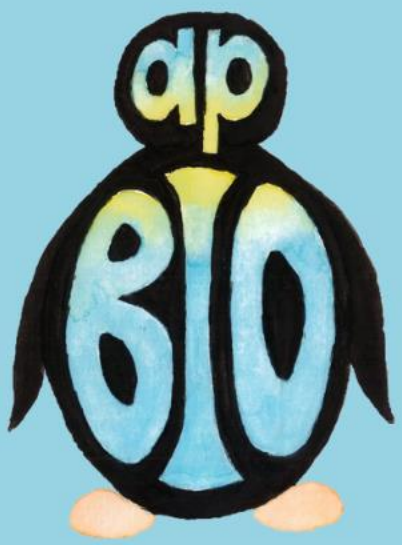


Plate has non transformed bacteria & no antibiotics

A. I

Plate I has the wild-type E. coli (non-transformed bacteria) and no ampicillin (no antibotics)

It has a lawn of growth because there is no antibotic to inhibit the bacterial growth.

# AP BIO INSTA-REVIEW

TOPIC

6.8

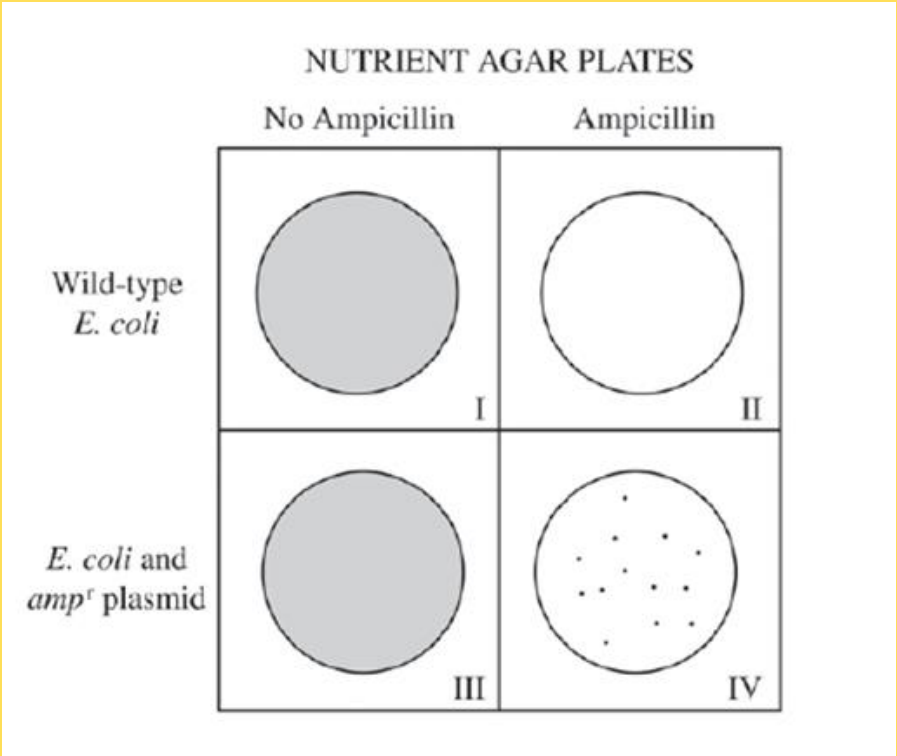


**Why is there no growth on plate II?**

# AP BIO INSTA-REVIEW

TOPIC

6.8

Why is there no growth on plate II?

Bacteria is not transformed and there is antibiotic in the agar which restricts growth.

# AP BIO INSTA-REVIEW

TOPIC

6.8

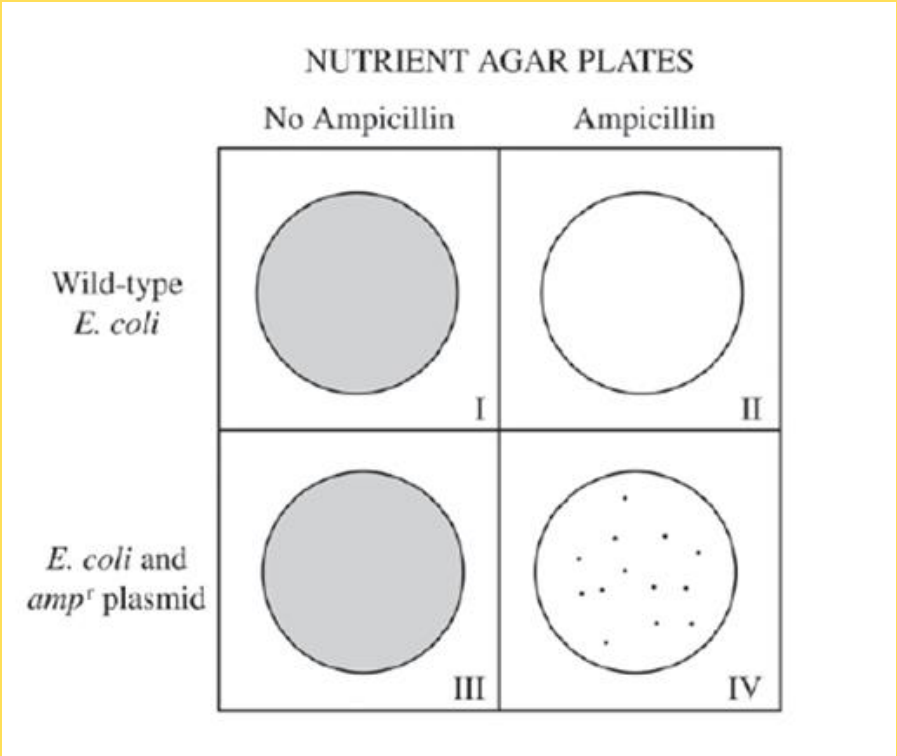


**What is function of plates I and III?**

@APBIOPENGUINS

# AP BIO INSTA-REVIEW

TOPIC
6.8

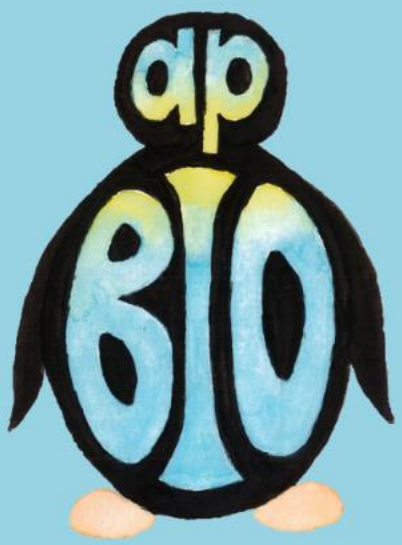


What is function of plates I and III?

Control:
Positive control- you are verifying that the bacteria is viable. You need to be sure that the bacteria would grow in the absence of the antibiotic to know that the antibiotic killed non-resistant bacteria (explains plates II and IV)

# AP BIO INSTA-REVIEW

TOPIC

6.8

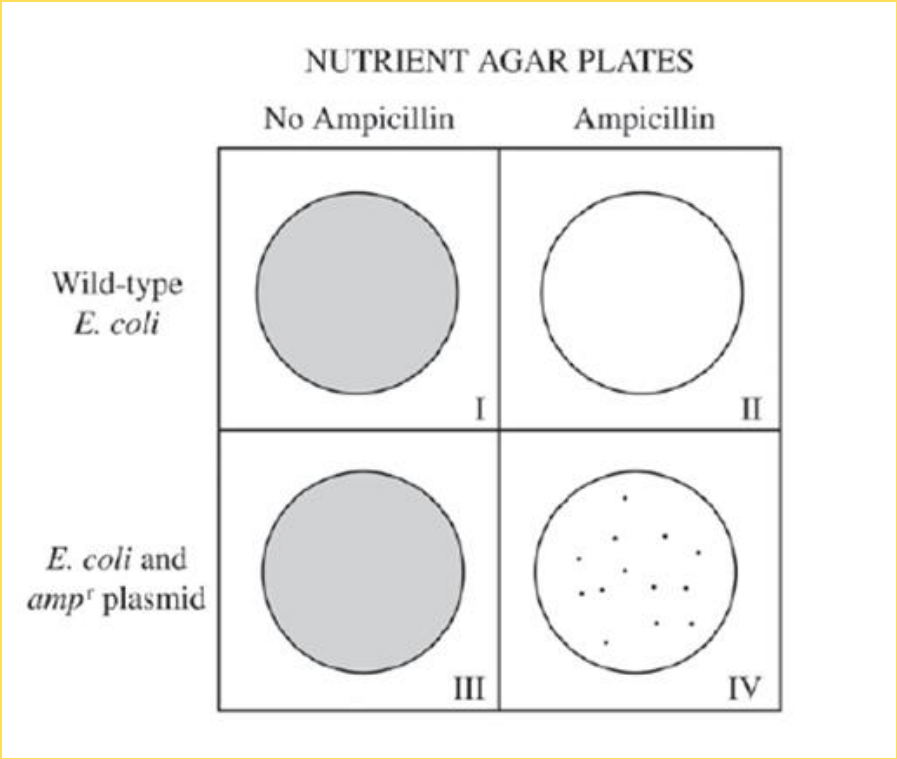


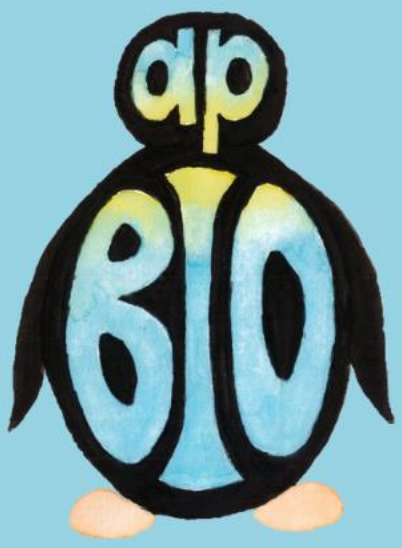


If plasmid also had the gene to synthesize insulin...
Which plate has the highest % of insulin producing bacteria?

A. I

B. II

C. III

D. IV

# AP BIO INSTA-REVIEW

TOPIC

6.8

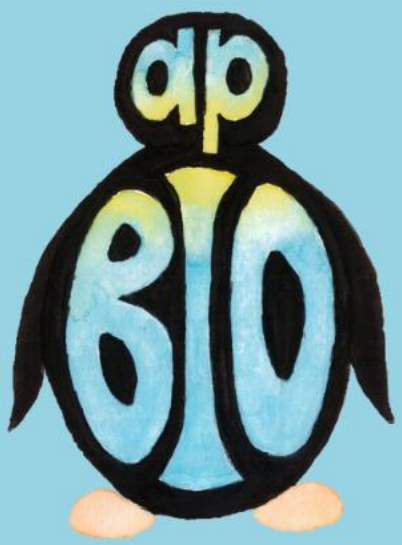


If plasmid also had the gene to synthesize insulin...
Which plate has the highest % of insulin producing bacteria?
D. IV

Plate IV has E. coli/*amp* plasmid and ampicillin. The ampicillin will restrict the growth of the non-transformed bacteria. The only bacteria that will grow on this plate is the bacteria with the plasmid containing the gene to synthesize insulin, so 100% of the bacteria are insulin producing bacteria.

# AP BIO INSTA-REVIEW

TOPIC

6.8

DNA is ___ because of the ____.

A. Negatively charged; hydroxyl group
B. Negatively charged; phosphate group
C. Positively charged; hydroxyl group
D. Positively charged; phosphate group

# AP BIO INSTA-REVIEW

TOPIC

6.8

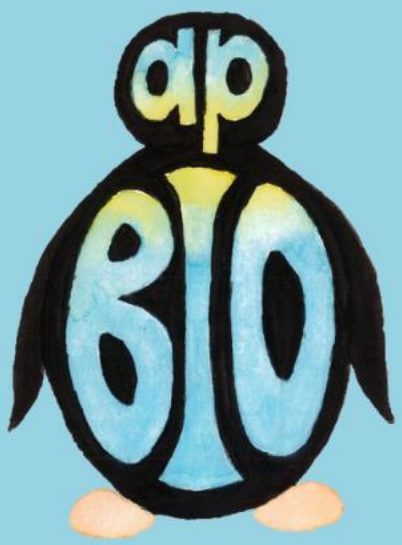


DNA is ___ because of the ____.

B. Negatively charged; phosphate group

DNA is negatively charged because of the phosphate group. Phosphate is $PO_4^{2-}$ and DNA has an alternating sugar and phosphate backbone.

# AP BIO INSTA-REVIEW

TOPIC

6.8

Gel electrophoresis separates molecules based on

A. Charge and Polarity
B. Polarity and Weight
C. Weight and Size
D. Size and Charge

# AP BIO INSTA-REVIEW

TOPIC 6.8

Gel electrophoresis separates molecules based on

D. Size and Charge

Gel electrophoresis involves a gel with pores that allow for materials to be separated by size. Electrophoresis involves using an electrical current so the charge of the material will allow for movement through the gel.

# AP BIO INSTA-REVIEW

TOPIC

6.8

In a gel electrophoresis...

A. More numerous sizes are near the wells

B. Less numerous sizes are near the wells

C. Larger molecules are near the wells

D. Shorter molecules are near the wells

# AP BIO INSTA-REVIEW

TOPIC

6.8

In a gel electrophoresis...

C. Larger molecules are near the wells

The large molecules will be unable to pass through the pores as quickly and will be located near the wells (where the DNA was added to the gel). Smaller molecules will travel faster and thus farther.

# AP BIO INSTA-REVIEW

TOPIC

6.8

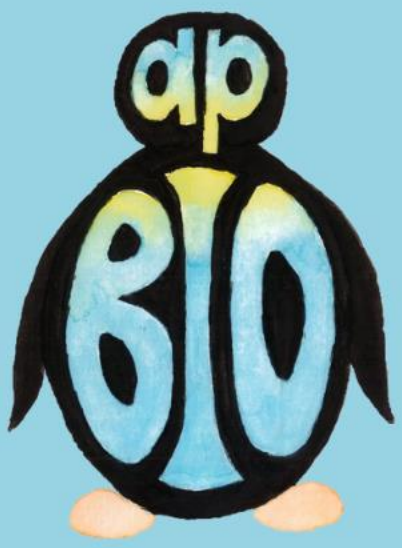


**What does a thicker band represent in a gel?**

A. There's more DNA material present in that band

B. There's more glucose available in that band

C. There's more mutation in the DNA fragment present

D. There's more radioactive material present in that band

# AP BIO INSTA-REVIEW

TOPIC
6.8

What does a thicker band represent in a gel?

A. There's more DNA material present in that band

The DNA that is the same length will travel the same distance. If multiple fragments travel the same distance, it will cause the band in the gel to be thicker.

# AP BIO INSTA-REVIEW

TOPIC

6.8

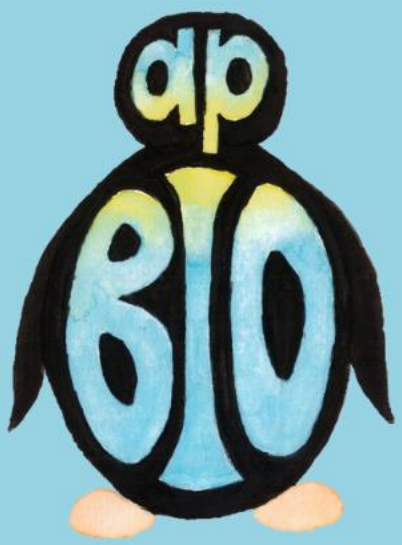


What is used to cut the DNA into fragments for the gel?

A. Ligase from eukaryotes
B. Ligase from prokaryotes
C. Restriction enzymes from eukaryotes
D. Restriction enzymes from prokaryotes

# AP BIO INSTA-REVIEW

TOPIC

6.8

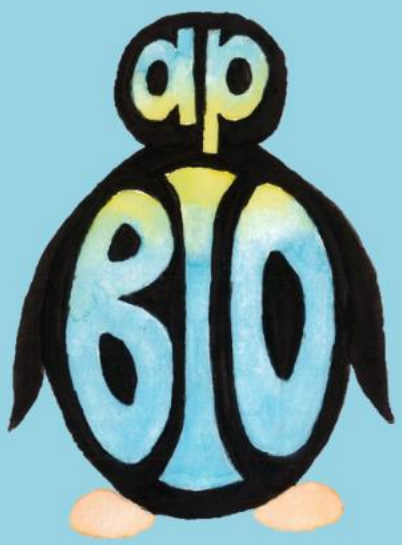


What is used to cut the DNA into fragments for the gel?

D. Restriction enzymes from prokaryotes

Restriction enzymes will cut the DNA at restriction sites. The prokaryotes use restriction enzymes to cleave foreign DNA.

# AP BIO INSTA-REVIEW

TOPIC

6.8

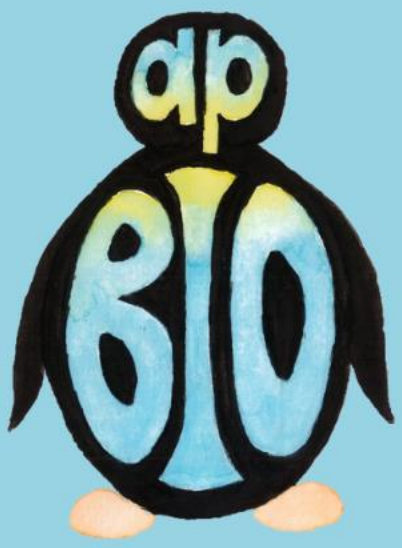


What does PCR stand for?

A. Place for cellular respiration

B. Primase cytosine reactants

C. Polymerase chain reaction

D. Preferred chemical reaction

# AP BIO INSTA-REVIEW

TOPIC

6.8

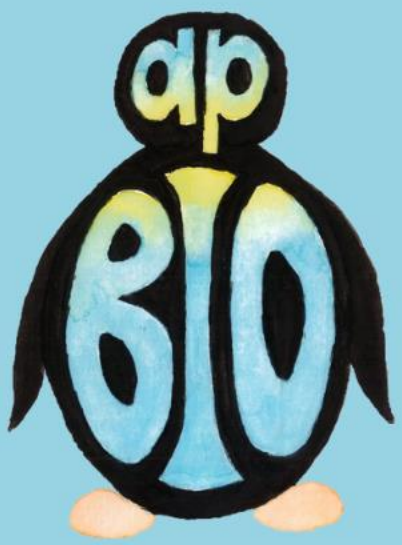


What does PCR stand for?

C. Polymerase chain reaction

PCR stands for Polymerase Chain Reaction. This is a process that will amplify a segment of DNA using a thermocycler, DNA polymerase, a primer and DNA nucleotides.

# AP BIO INSTA-REVIEW

TOPIC

6.8

What are the steps involved in PCR?

# AP BIO INSTA-REVIEW

TOPIC

6.8

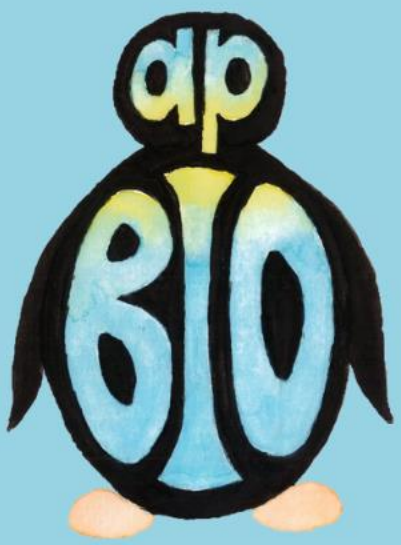


**What are the steps involved in PCR?**

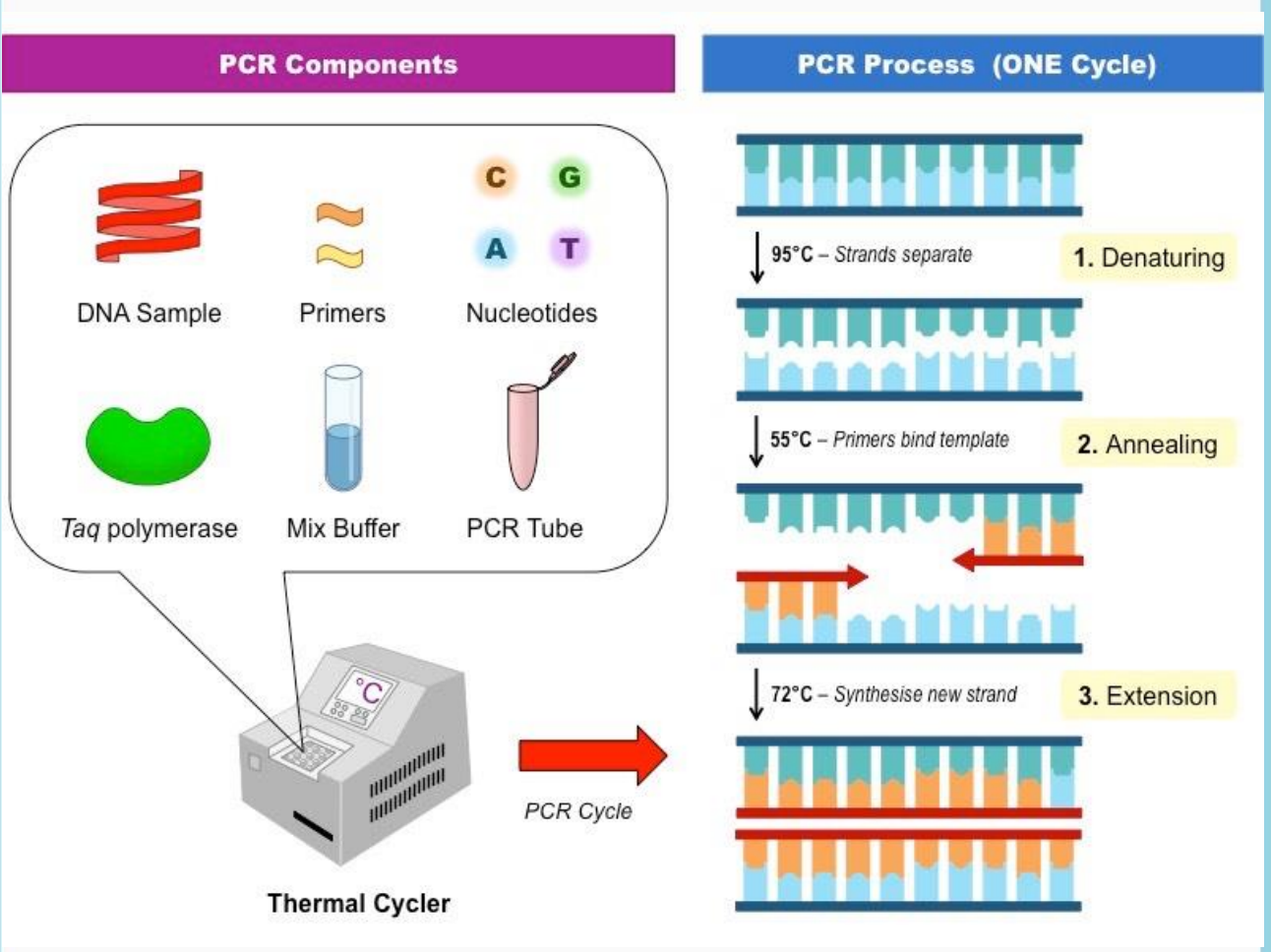

# AP BIO INSTA-REVIEW

TOPIC

6.8

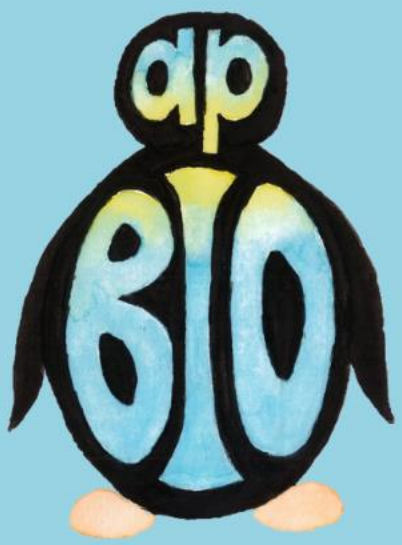


Where does the heat resistant polymerase come from?

A. Fire-resistant plants

B. Monkeys

C. Nucleus

D. Thermophiles

# AP BIO INSTA-REVIEW

TOPIC

6.8

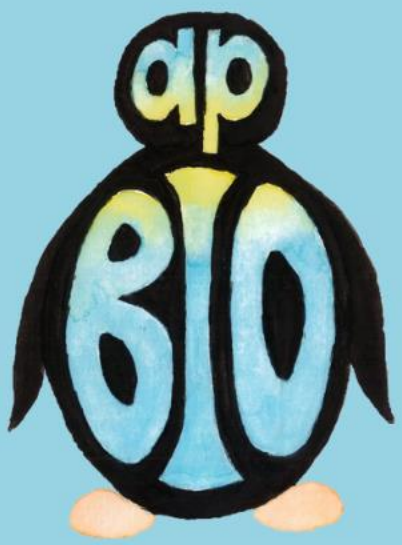


Where does the heat resistant polymerase come from?

D. Thermophiles

DNA polymerase is an enzyme (and a protein). Recall, heat will denature proteins. The process of PCR has repeated heating and cooling which would denature the enzyme. The thermophiles are bacteria that thrive at extremely high temperatures.

# AP BIO INSTA-REVIEW

TOPIC

6.8

Plasmid makes bacteria resistant to ampicillin and able to synthesize the green glow protein. Which plate will have highest percent of growth?

A. Plate with nutrients and no ampicillin present

B. Plate with ampicillin and nutrient present

# AP BIO INSTA-REVIEW

TOPIC

6.8

Plasmid makes bacteria resistant to ampicillin and able to synthesize the green glow protein. Which plate will have highest percent of growth?

A. Plate with nutrients and no ampicillin present

Not all bacteria will be transformed, so the plate with nutrient only would have a lawn of growth while the plate with ampicillin would have colonies. Read the question carefully, it said highest percent of growth.

# AP BIO INSTA-REVIEW

TOPIC

6.8

Plasmid makes bacteria resistant to ampicillin and able to synthesize the green glow protein. Which plate will have higher amount of glowing bacteria?

A. Plate with nutrients and no ampicillin present

B. Plate with ampicillin and nutrient present

# AP BIO INSTA-REVIEW

TOPIC

6.8

Plasmid makes bacteria resistant to ampicillin and able to synthesize the green glow protein. Which plate will have higher amount of glowing bacteria?

B. Plate with ampicillin and nutrient present

The plate with the ampicillin will restrict the growth to the transformed bacteria only. All of the bacteria on this plate will be transformed, thus will glow.

# AP BIO INSTA-REVIEW

TOPIC

6.8

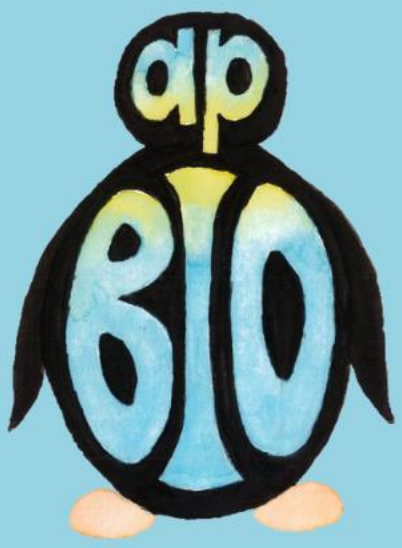


**What happens during DNA sequencing?**

# AP BIO INSTA-REVIEW

TOPIC

6.8

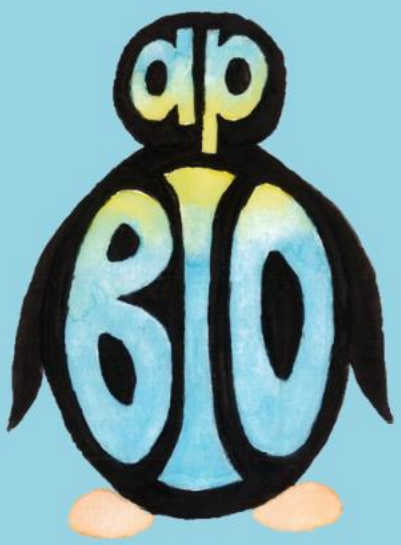


## What happens during DNA sequencing?

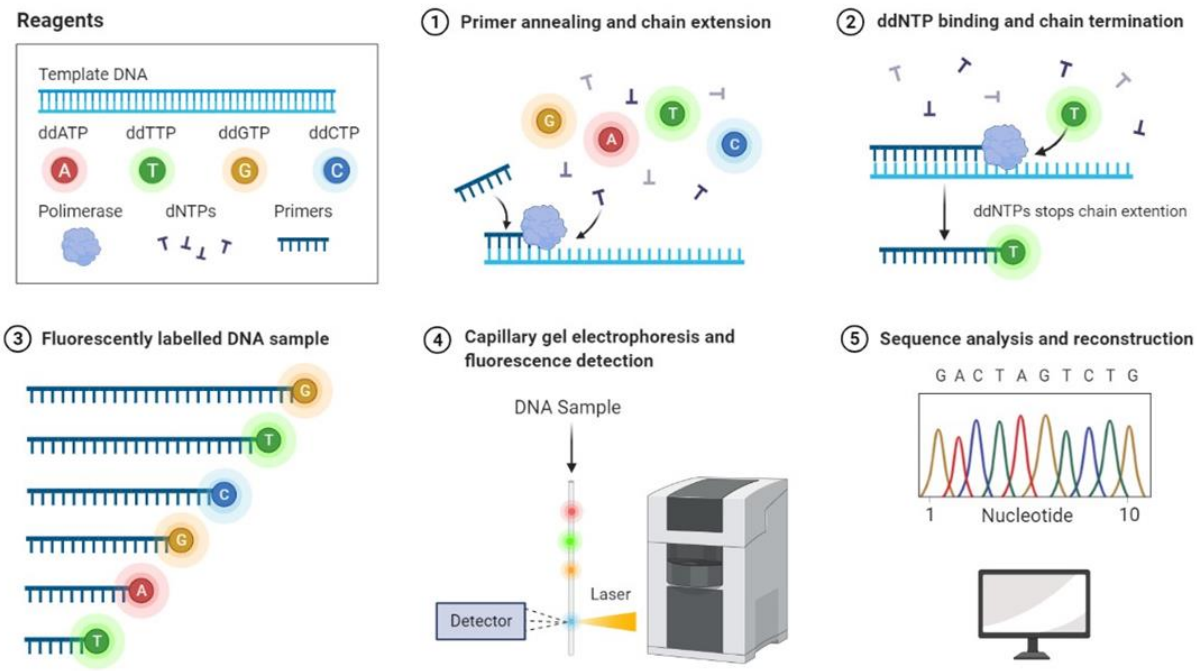


@APBIOPENGUINS